CHAPTER 13

# Chapter Standardized Test

**TEST-TAKING STRATEGY** When taking a test, first tackle the questions that you know are easy for you to answer. Then go back and answer questions that you suspect will take you extra time and effort.

**1.**

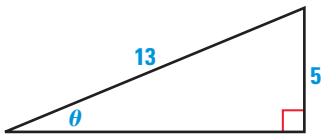

**MULTIPLE CHOICE** Given the diagram, which equation is correct?

Ⓐ $\sec\theta = \frac{12}{13}$ Ⓑ $\cot\theta = \frac{12}{5}$

Ⓒ $\cos\theta = \frac{5}{13}$ Ⓓ $\csc\theta = \frac{12}{5}$

Ⓔ $\sin\theta = \frac{13}{5}$

**2. MULTIPLE CHOICE** Suppose $(8, -15)$ is a point on the terminal side of an angle $\theta$ in standard position. Which equation is *not* true?

Ⓐ $\csc\theta = -\frac{15}{17}$ Ⓑ $\cos\theta = \frac{8}{17}$

Ⓒ $\tan\theta = -\frac{15}{8}$ Ⓓ $\cot\theta = -\frac{8}{15}$

Ⓔ $\sec\theta = \frac{17}{8}$

**3. MULTIPLE CHOICE** What is the value of $\cos 765°$?

Ⓐ $\frac{\sqrt{2}}{2}$ Ⓑ $\frac{2\sqrt{3}}{3}$ Ⓒ $\sqrt{2}$

Ⓓ 2 Ⓔ undefined

**4. MULTIPLE CHOICE** What is the value of $\sin\left(-\frac{13\pi}{6}\right)$?

Ⓐ $-\frac{\sqrt{3}}{2}$ Ⓑ $-\frac{\sqrt{2}}{2}$ Ⓒ $-\frac{1}{2}$

Ⓓ $\frac{1}{2}$ Ⓔ 1

**5. MULTIPLE CHOICE** What is the solution of the equation $\sin\theta = -\frac{3}{8}$, where $180° < \theta < 270°$?

Ⓐ $-202.02°$ Ⓑ $-22.02°$ Ⓒ $22.02°$

Ⓓ $202.02°$ Ⓔ $222.02°$

**6.**

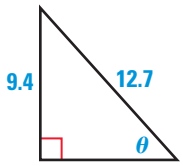

**MULTIPLE CHOICE** What is the approximate value of $\theta$ in the triangle shown?

Ⓐ 36.5° Ⓑ 42.3° Ⓒ 47.7°

Ⓓ 48.9° Ⓔ 52.6°

**7.**

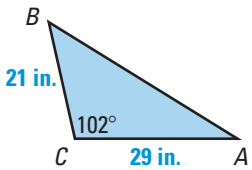

**MULTIPLE CHOICE** What is the area of the triangle shown?

Ⓐ about 182.4 in.$^2$ Ⓑ about 297.8 in.$^2$

Ⓒ about 300.8 in.$^2$ Ⓓ about 304.5 in.$^2$

Ⓔ about 595.7 in.$^2$

**8.**

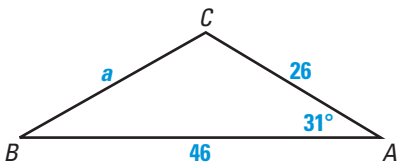

**MULTIPLE CHOICE** What is the value of $a$ in the triangle shown?

Ⓐ about 24.6 Ⓑ about 27.2

Ⓒ about 28.9 Ⓓ about 29.2

Ⓔ about 30.5

**9. MULTIPLE CHOICE** Which equation is an $xy$-equation for the parametric equations $x = 5t - 9$ and $y = -3t + 11$?

Ⓐ $y = \frac{3}{5}x + \frac{28}{5}$ Ⓑ $y = -\frac{3}{5}x + \frac{82}{5}$

Ⓒ $y = -\frac{3}{5}x - \frac{82}{5}$ Ⓓ $y = -\frac{3}{5}x - \frac{28}{5}$

Ⓔ $y = -\frac{3}{5}x + \frac{28}{5}$

**QUANTITATIVE COMPARISON** **In Exercises 10–12, choose the statement that is true about the given quantities.**

(A) The quantity in column A is greater.

(B) The quantity in column B is greater.

(C) The two quantities are equal.

(D) The relationship cannot be determined from the given information.

| | Column A | Column B |
|---|---|---|
| **10.** | Solution of $\tan\theta = -\sqrt{3}$, where $270° \le \theta \le 360°$ | Solution of $\sin\theta = -\frac{\sqrt{2}}{2}$, where $270° \le \theta \le 360°$ |
| **11.** | Area of a sector with $r = 5$ in. and $\theta = 60°$ | Area of a sector with $r = 6$ in. and $\theta = 45°$ |
| **12.** | Area of a triangle with side lengths 5 cm, 8 cm, and 11 cm | Area of a triangle with side lengths 7 cm, 7 cm, and 12 cm |

**13.**

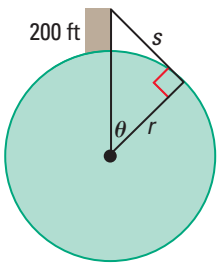

**MULTI-STEP PROBLEM** You are enjoying the view at the top of a 200 foot tall building on a clear day. To find the distance you can see to the horizon, you draw the diagram at the right.

*Not drawn to scale*

**a.** Find the value of $\theta$ in the diagram. Use 3960 miles for the value of $r$.

**b.** Use your answer to part (a) to find the distance $s$ you can see to the horizon.

**c.** How much farther could you see to the horizon if the building were 400 feet tall?

**d.** **CRITICAL THINKING** Write a general formula for finding the distance $s$ you can see to the horizon from the top of a building that is $h$ feet tall.

**14.**

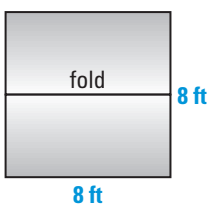

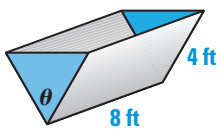

**MULTI-STEP PROBLEM** A trough can be made by folding a rectangular piece of metal in half and then enclosing the ends. The volume of water the trough can hold depends on how far you bend the metal.

**a.** Predict the value of $\theta$ that will maximize the volume of the trough shown.

**b.** Find the volume of the trough as a function of $\theta$. (*Hint:* You will need to find the area of one of the triangular faces.)

**c.** **CRITICAL THINKING** Find the value of $\theta$ that maximizes the volume. What is the maximum volume? How close was your prediction?

**15.**

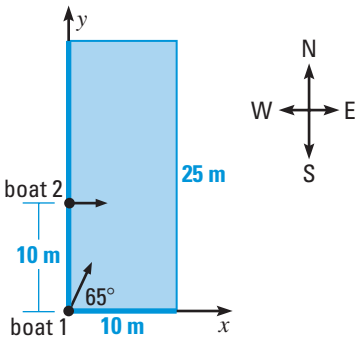

**MULTI-STEP PROBLEM** Two motorized toy boats are released in a pool at time $t = 0$. Boat 1 travels 65° north of east at a rate of 0.75 meter per second. Boat 2 travels due east at a rate of 0.5 meter per second.

**a.** Write a set of parametric equations to describe the path of each boat.

**b.** At what point will each boat hit the east edge of the pool?

**c.** At what point do the paths of the two boats cross?

**d.** *Writing* If the two boats are released at the same time, will they collide? If so, how many seconds after the boats are released? If not, explain why not.